Pattern Block Chart

Complete each row of the chart by naming values for each block. The value of each block must relate to the given value on that row.

	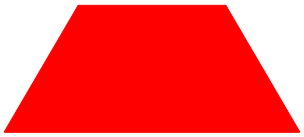	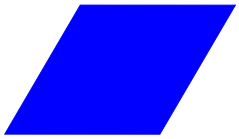	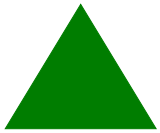
1			
			1
		1	
	1		
$\frac{1}{2}$			
	$\frac{1}{3}$		
		$\frac{1}{4}$	